Shade the Fraction

Name: _____ Date: _____

Color the right number of parts to show each fraction.

1

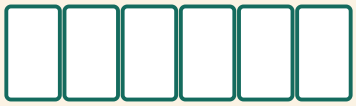

$\frac{2}{6}$ →

2

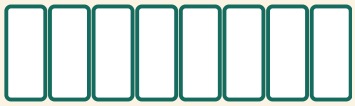

$\frac{3}{8}$ →

3

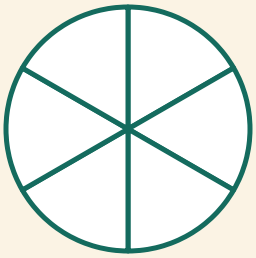

$\frac{5}{6}$ →

4

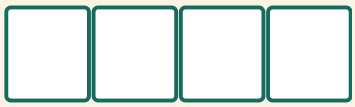

$\frac{2}{4}$ →

5

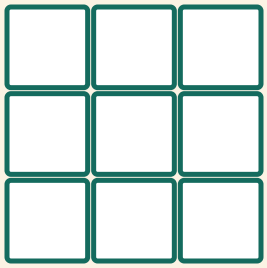

$\frac{7}{9}$ →

6

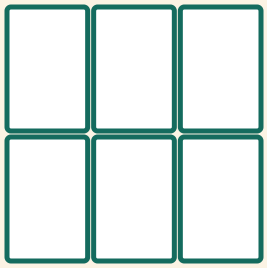

$\frac{1}{6}$ →