Find the Whole

Name: _____ Date: _____

The small bar is one part. Circle the bar that shows the WHOLE.

1

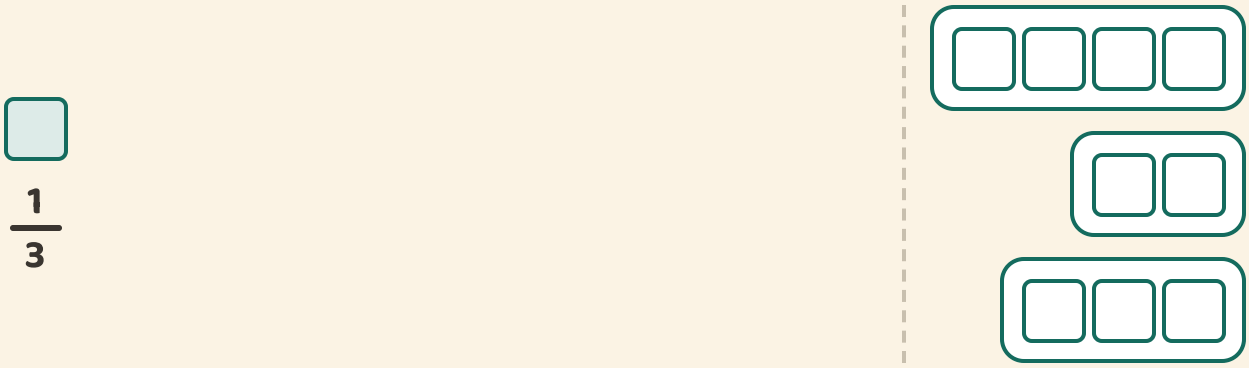

2

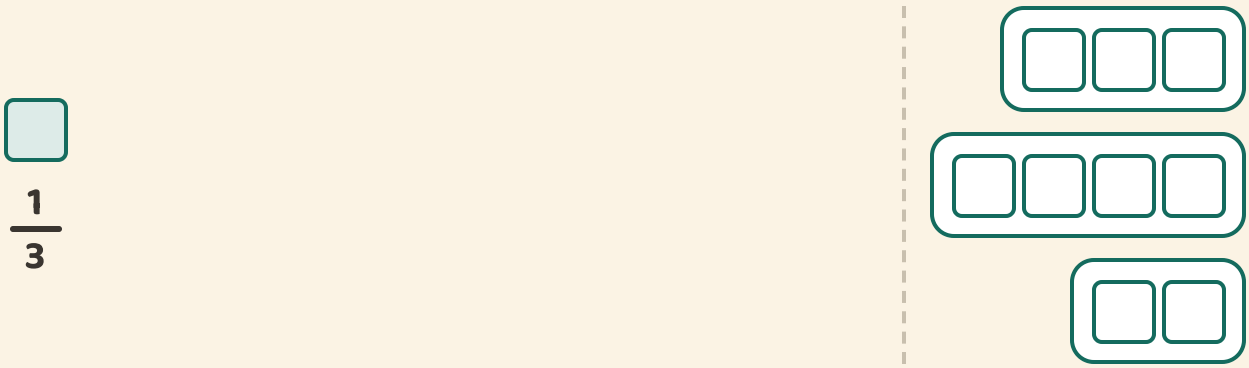

3

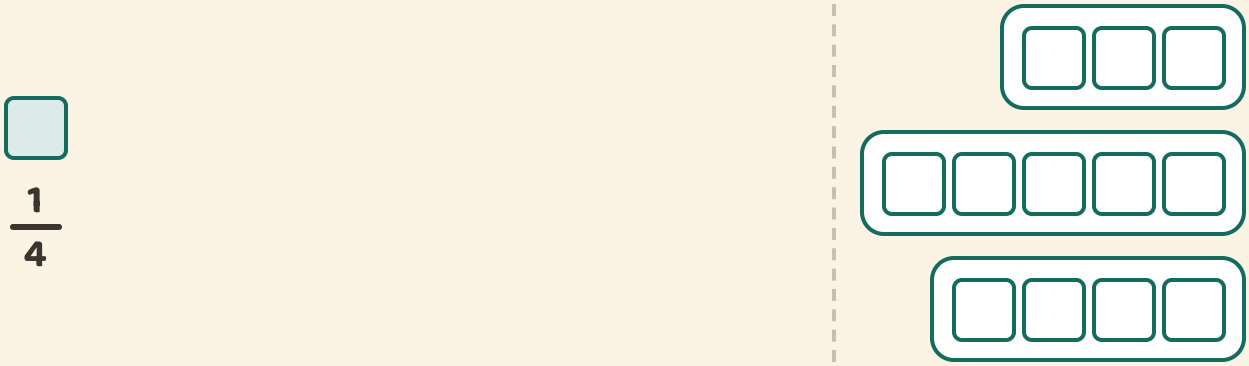