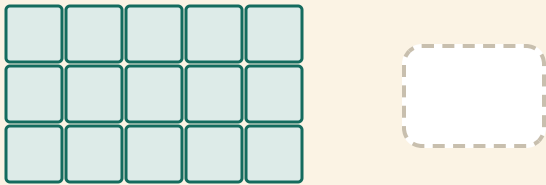


Walk the Edge

Name: _____ Date: _____


★ Count the unit edges around each rectangle. Write the perimeter.

1




A 3x5 grid of light blue squares is shown on the left. To its right is a dashed rectangle outline that is 3 units high and 5 units wide.

2



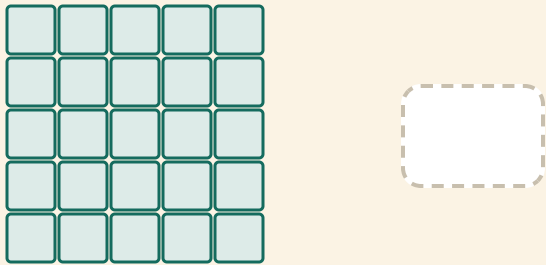
A 4x3 grid of light blue squares is shown on the left. To its right is a dashed rectangle outline that is 4 units high and 3 units wide.

3



A 3x3 grid of light blue squares is shown on the left. To its right is a dashed rectangle outline that is 3 units high and 3 units wide.

4



A 5x5 grid of light blue squares is shown on the left. To its right is a dashed rectangle outline that is 5 units high and 5 units wide.