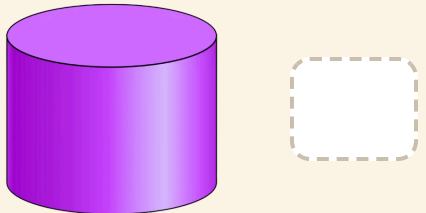


Count the Faces

Name: _____ Date: _____

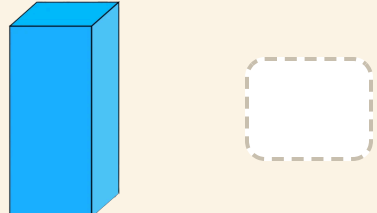
★ Write how many flat faces each solid has.

1



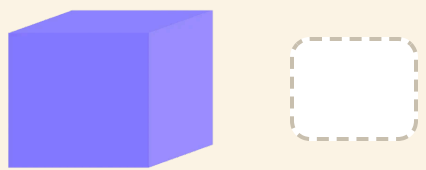
A purple cylinder is shown on the left. To its right is a dashed square box for writing the number of flat faces.

2



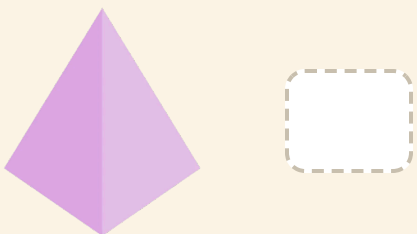
A blue rectangular prism is shown on the left. To its right is a dashed square box for writing the number of flat faces.

3



A blue cube is shown on the left. To its right is a dashed square box for writing the number of flat faces.

4



A purple pyramid is shown on the left. To its right is a dashed square box for writing the number of flat faces.