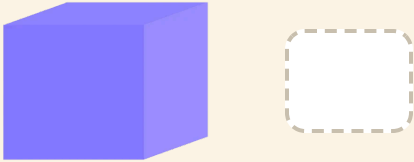


Count the Edges

Name: _____ Date: _____

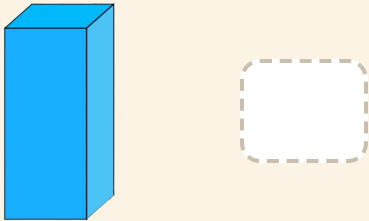
★ Write how many edges each solid has.

1



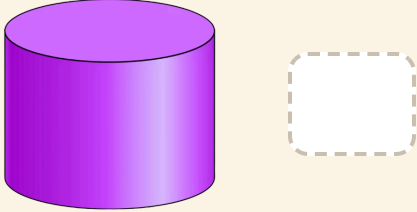
A purple cube is shown on the left. To its right is a dashed rectangular box intended for the student to write the number of edges.

2



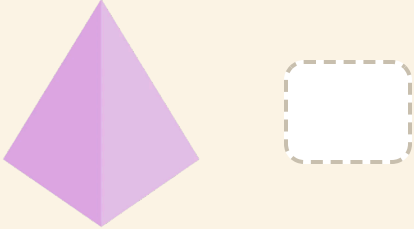
A blue rectangular prism is shown on the left. To its right is a dashed rectangular box intended for the student to write the number of edges.

3



A purple cylinder is shown on the left. To its right is a dashed rectangular box intended for the student to write the number of edges.

4



A purple pyramid is shown on the left. To its right is a dashed rectangular box intended for the student to write the number of edges.