


Count the Corners

Name: _____ Date: _____

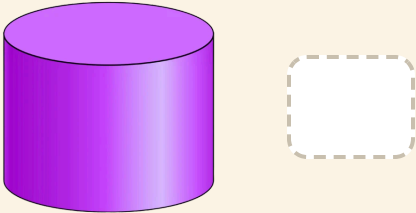
★ Write how many corners each solid has.

1



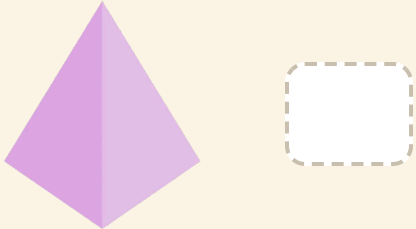
A blue cube is shown on the left. To its right is a dashed square box intended for the student to write the number of corners.

2



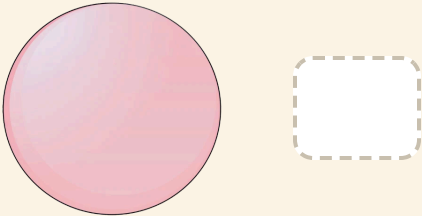
A purple cylinder is shown on the left. To its right is a dashed square box intended for the student to write the number of corners.

3



A purple pyramid is shown on the left. To its right is a dashed square box intended for the student to write the number of corners.

4



A red sphere is shown on the left. To its right is a dashed square box intended for the student to write the number of corners.