How Many Mirror Lines?

Name: _____ Date: _____

Write how many mirror lines each shape has.

1

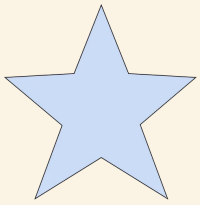

2

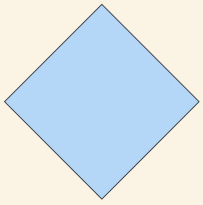

3

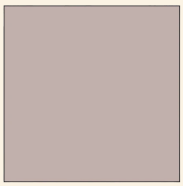

4

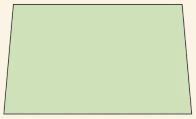

5

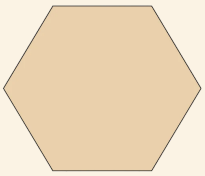

6

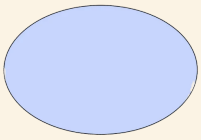