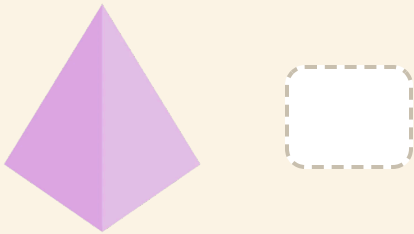


Count the Faces

Name: _____ Date: _____

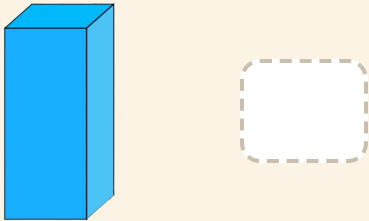
★ Write how many flat faces each solid has.

1



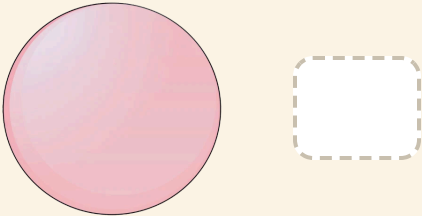
A purple square pyramid is shown. To its right is a dashed rectangular box for writing the number of flat faces.

2




A blue rectangular prism is shown. To its right is a dashed rectangular box for writing the number of flat faces.

3



A pink sphere is shown. To its right is a dashed rectangular box for writing the number of flat faces.

4



A purple cube is shown. To its right is a dashed rectangular box for writing the number of flat faces.