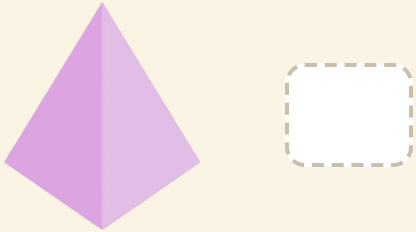


# Count the Edges

Name: \_\_\_\_\_ Date: \_\_\_\_\_

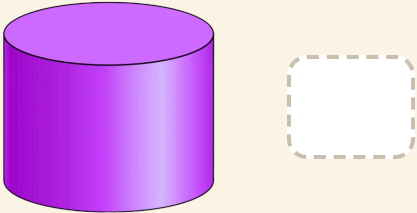
★ Write how many edges each solid has.

1



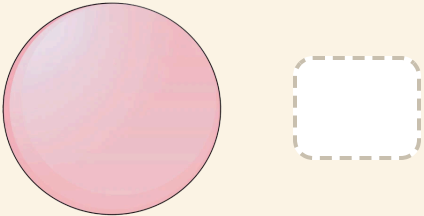
A purple square pyramid is shown on the left. To its right is a dashed rectangular box for writing the number of edges.

2



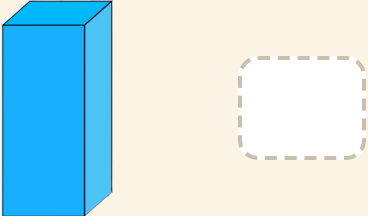
A purple cylinder is shown on the left. To its right is a dashed rectangular box for writing the number of edges.

3



A pink sphere is shown on the left. To its right is a dashed rectangular box for writing the number of edges.

4



A blue rectangular prism is shown on the left. To its right is a dashed rectangular box for writing the number of edges.