Count the Sides

Name: _____ Date: _____

Count the sides of each shape. Write the number.

1

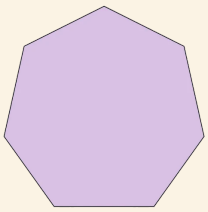

2

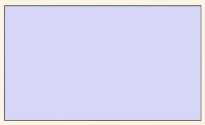

3

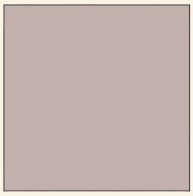

4

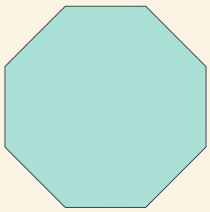

5

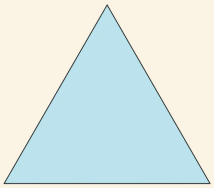

6

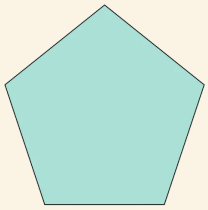