Short to Long

Name: _____ Date: _____

Measure each object with its squares. Number them 1 (shortest) to 3 (longest).

1

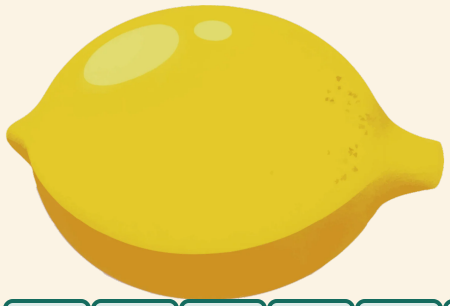

2

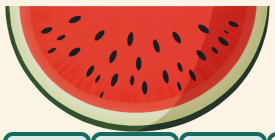

3

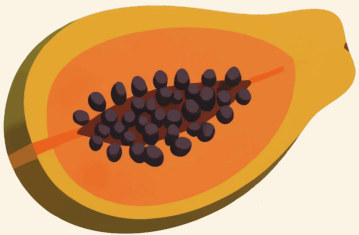