Cube Towers

Name: _____ Date: _____

Count all the cubes in each tower. Write the total.

1

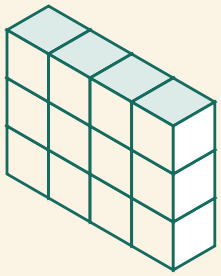

2

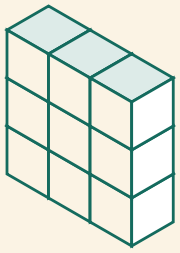

3

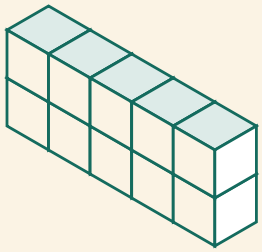

4

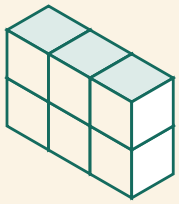