How Much Longer?

Name: _____ Date: _____

Measure both objects. Write how many units longer one is.

1

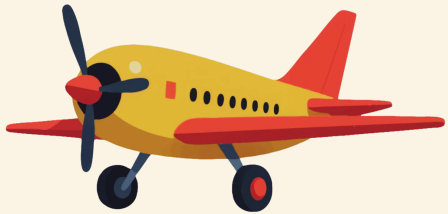

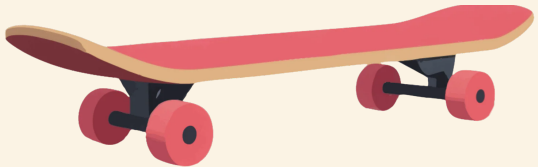

Δ

2

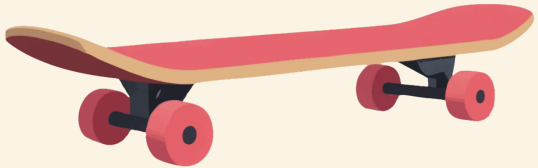

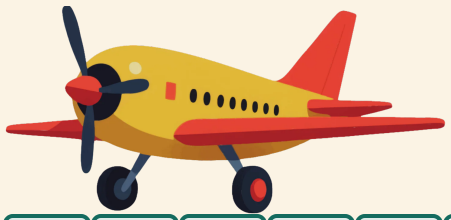

Δ