# Picture Addition

Name: _____ Date: _____

Count both groups. Write how many altogether.

**1**

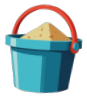 + 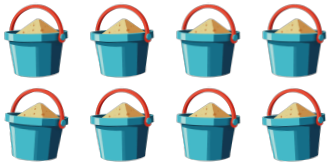 = ☐

**2**

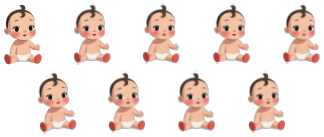 + 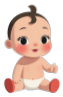 = ☐

**3**

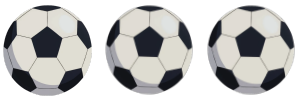 + 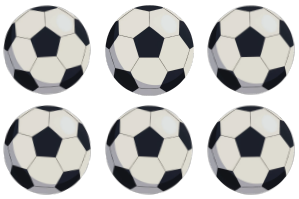 = ☐

**4**

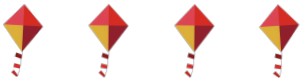 + 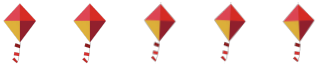 = ☐