Add the Pictures

Name: _____ Date: _____

Count both groups. Write how many altogether.

1

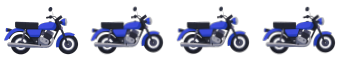 + 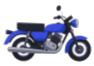 = ☐

2

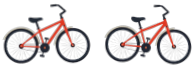 + 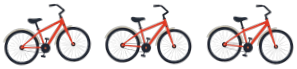 = ☐

3

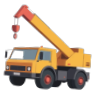 + 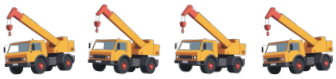 = ☐

4

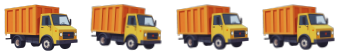 + 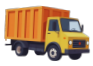 = ☐

5

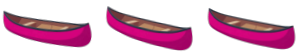 + 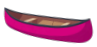 = ☐