


On the Hour

Name: _____ Date: _____

★ Read each clock. Circle the matching time.


1



9:00 8:00 9:30

The clock shows the hour hand pointing to 8 and the minute hand pointing to 12.


2



3:00 3:30 2:00

The clock shows the hour hand pointing to 2 and the minute hand pointing to 12.


3



7:00 6:00 7:30

The clock shows the hour hand pointing to 6 and the minute hand pointing to 12.

4



4:00 5:30 5:00

The clock shows the hour hand pointing to 4 and the minute hand pointing to 12.