


Half Past What?

Name: _____ Date: _____

★ Read each clock. Circle the matching time.


1



The clock face shows the hour hand between 3 and 4, and the minute hand pointing to 6. This represents 3:30.

3:30 4:30 3:00


2



The clock face shows the hour hand pointing to 2 and the minute hand pointing to 12. This represents 2:00.

2:00 3:00 3:30


3



The clock face shows the hour hand between 8 and 9, and the minute hand pointing to 6. This represents 8:30.

9:30 8:30 8:00

4



The clock face shows the hour hand between 1 and 2, and the minute hand pointing to 6. This represents 1:30.

1:30 2:30 1:00