


Half Past What?

Name: _____ Date: _____

★ Read each clock. Circle the matching time.


1



9:30 8:00 8:30

The clock shows the hour hand between 8 and 9, and the minute hand pointing to 6, representing 8:30.


2



6:00 7:30 7:00

The clock shows the hour hand pointing to 7 and the minute hand pointing to 12, representing 7:00.


3



5:00 6:30 6:00

The clock shows the hour hand between 6 and 7, and the minute hand pointing to 6, representing 6:30.

4



8:30 8:00 7:00

The clock shows the hour hand pointing to 8 and the minute hand pointing to 12, representing 8:00.