


# What Time Is It?

Name: \_\_\_\_\_ Date: \_\_\_\_\_

★ Read each clock. Circle the matching time.


1



9:00      9:05      12:45

The clock shows the hour hand pointing to 9 and the minute hand pointing to 12.


2



6:25      5:30      5:25

The clock shows the hour hand between 5 and 6, and the minute hand pointing to 5.


3



3:50      3:55      10:15

The clock shows the hour hand between 3 and 4, and the minute hand pointing to 10.

4



2:55      10:10      2:50

The clock shows the hour hand between 10 and 11, and the minute hand pointing to 2.