


What Time Is It?

Name: _____ Date: _____

★ Read each clock. Circle the matching time.


1



The clock face shows the hour hand between 11 and 12, and the minute hand pointing to 6. This represents the time 11:30.

11:30 6:55 11:35


2



The clock face shows the hour hand just past 9, and the minute hand pointing to 11. This represents the time 9:55.

9:55 10:45 9:50


3



The clock face shows the hour hand between 5 and 6, and the minute hand pointing to 8. This represents the time 5:40.

5:40 5:35 7:25

4



The clock face shows the hour hand between 4 and 5, and the minute hand pointing to 4. This represents the time 4:20.

4:20 5:20 4:25