


What Time Is It?

Name: _____ Date: _____

★ Read each clock. Circle the matching time.


1



9:40 8:45 8:50

The clock face shows the hour hand between 8 and 9, and the minute hand pointing to 9. This represents the time 8:45.


2



7:15 7:20 3:35

The clock face shows the hour hand between 7 and 8, and the minute hand pointing to 3. This represents the time 7:15.


3



10:05 1:50 10:10

The clock face shows the hour hand between 10 and 11, and the minute hand pointing to 2. This represents the time 10:10.

4



10:10 2:55 2:50

The clock face shows the hour hand between 10 and 11, and the minute hand pointing to 2. This represents the time 10:10.