


What Time Is It?

Name: _____ Date: _____

★ Read each clock. Circle the matching time.


1



The clock face shows the hour hand between 4 and 5, and the minute hand pointing to 2. This represents the time 4:10.

4:10 4:15 2:20


2



The clock face shows the hour hand between 7 and 8, and the minute hand pointing to 4. This represents the time 7:20.

7:20 4:35 7:25


3



The clock face shows the hour hand between 3 and 4, and the minute hand pointing to 3. This represents the time 3:15.

3:20 4:15 3:15

4



The clock face shows the hour hand between 7 and 8, and the minute hand pointing to 2. This represents the time 7:10.

2:40 7:10 2:35