


# What Time Is It?

Name: \_\_\_\_\_ Date: \_\_\_\_\_

★ Read each clock. Circle the matching time.


1



8:50      9:40      8:45

The clock shows the hour hand between 8 and 9, and the minute hand pointing to 10.


2



7:05      1:35      1:40

The clock shows the hour hand between 1 and 2, and the minute hand pointing to 7.


3



9:30      9:35      6:45

The clock shows the hour hand between 9 and 10, and the minute hand pointing to 6.

4



11:40      8:55      11:45

The clock shows the hour hand between 11 and 12, and the minute hand pointing to 8.