


# What Time Is It?

Name: \_\_\_\_\_ Date: \_\_\_\_\_

★ Read each clock. Circle the matching time.


1



The clock face shows the hour hand between 6 and 7, and the minute hand pointing to 4. This represents the time 6:20.

4:30      6:20      6:25


2



The clock face shows the hour hand between 10 and 11, and the minute hand pointing to 6. This represents the time 10:30.

10:35      6:50      10:30


3



The clock face shows the hour hand between 9 and 10, and the minute hand pointing to 3. This represents the time 9:15.

9:20      9:15      3:45

4



The clock face shows the hour hand between 11 and 12, and the minute hand pointing to 2. This represents the time 11:10.

2:55      11:15      11:10