


# What Time Is It?

Name: \_\_\_\_\_ Date: \_\_\_\_\_

★ Read each clock. Circle the matching time.


1



2:00      11:10      2:55

Detailed description: A circular analog clock with a green border and numbers 1-12. The hour hand is between 2 and 3, and the minute hand is pointing to 11.


2



3:50      10:15      3:55

Detailed description: A circular analog clock with a green border and numbers 1-12. The hour hand is between 3 and 4, and the minute hand is pointing to 10.


3



9:20      4:45      9:25

Detailed description: A circular analog clock with a green border and numbers 1-12. The hour hand is between 9 and 10, and the minute hand is pointing to 5.

4



10:35      7:50      7:55

Detailed description: A circular analog clock with a green border and numbers 1-12. The hour hand is between 7 and 8, and the minute hand is pointing to 10.