


What Time Is It?

Name: _____ Date: _____

★ Read each clock. Circle the matching time.


1



12:15 3:00 3:05

The clock shows the hour hand pointing to 3 and the minute hand pointing to 12.


2



3:40 8:20 8:15

The clock shows the hour hand between 8 and 9, and the minute hand pointing to 4.


3



2:05 1:10 2:10

The clock shows the hour hand between 2 and 3, and the minute hand pointing to 2.

4



9:35 7:45 7:50

The clock shows the hour hand between 7 and 8, and the minute hand pointing to 9.