


# What Time Is It?

Name: \_\_\_\_\_ Date: \_\_\_\_\_

★ Read each clock. Circle the matching time.


1



The clock face shows the hour hand pointing exactly at 11 and the minute hand pointing exactly at 12.

11:05      12:55      11:00


2



The clock face shows the hour hand pointing slightly past 2 and the minute hand pointing at 4.

2:25      4:10      2:20


3



The clock face shows the hour hand pointing between 10 and 11, closer to 11, and the minute hand pointing at 9.

10:40      10:45      8:50

4



The clock face shows the hour hand pointing slightly past 6 and the minute hand pointing at 3.

2:30      6:15      6:10