


Quarter Hours

Name: _____ Date: _____

★ Read each clock. Circle the matching time.


1



The clock face shows the hour hand between 9 and 10, and the minute hand pointing exactly at 3. This represents the time 9:15.

3:45 9:15 9:30


2



The clock face shows the hour hand between 8 and 9, and the minute hand pointing exactly at 3. This represents the time 8:15.

3:40 8:15 8:30


3



The clock face shows the hour hand between 1 and 2, and the minute hand pointing exactly at 3. This represents the time 1:15.

3:05 1:15 1:30

4



The clock face shows the hour hand between 11 and 12, and the minute hand pointing exactly at 6. This represents the time 11:30.

11:45 6:55 11:30