How Much Time Passed?

Name: _____ Date: _____

Compare the two clocks. Write how many hours passed.

1

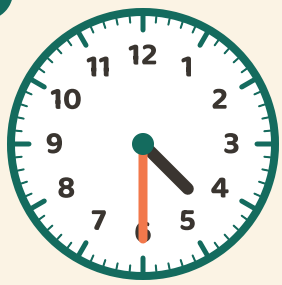

→

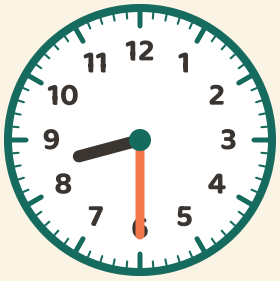

2

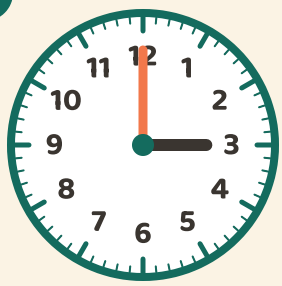

→

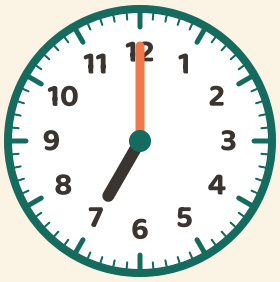

3

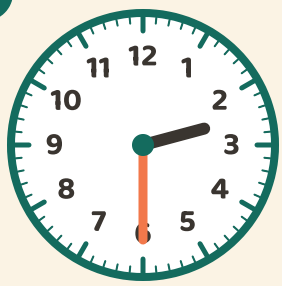

→

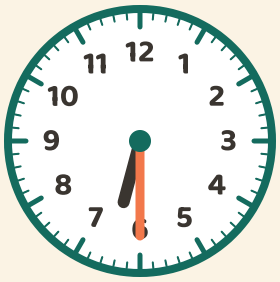

4

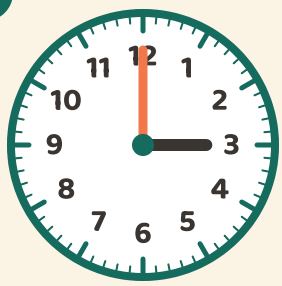

→

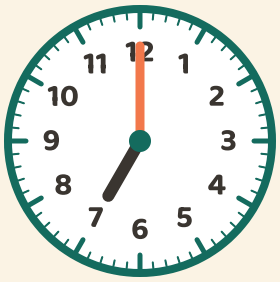