


To the Minute

Name: _____ Date: _____

★ Read each clock. Circle the matching time.


1



The clock face shows the hour hand between 7 and 8, closer to 8, and the minute hand pointing to 9. This represents the time 7:43.

7:43 8:35 7:42


2



The clock face shows the hour hand just past 7 and the minute hand pointing to 1. This represents the time 7:02.

1:35 7:02 7:01


3



The clock face shows the hour hand just past 8 and the minute hand pointing to 1. This represents the time 8:05.

1:41 1:40 8:05

4



The clock face shows the hour hand just past 8 and the minute hand pointing to 2. This represents the time 8:10.

8:10 2:40 8:09