


To the Minute

Name: _____ Date: _____

★ Read each clock. Circle the matching time.


1



4:40 8:19 8:20

The clock shows the hour hand between 8 and 9, and the minute hand pointing to 4.


2



9:30 6:43 6:44

The clock shows the hour hand between 6 and 7, and the minute hand pointing to 9.


3



4:50 10:20 4:49

The clock shows the hour hand between 10 and 11, and the minute hand pointing to 4.

4



9:03 1:45 9:02

The clock shows the hour hand on 9, and the minute hand pointing to 1.