


To the Minute

Name: _____ Date: _____

★ Read each clock. Circle the matching time.


1



9:36 9:37 7:45

The clock shows the hour hand between 9 and 10, and the minute hand pointing to 6.


2



2:40 8:10 2:39

The clock shows the hour hand between 2 and 3, and the minute hand pointing to 8.


3



7:05 1:35 1:34

The clock shows the hour hand between 1 and 2, and the minute hand pointing to 7.

4



8:50 10:43 10:42

The clock shows the hour hand between 10 and 11, and the minute hand pointing to 8.