


# To the Minute

Name: \_\_\_\_\_ Date: \_\_\_\_\_

★ Read each clock. Circle the matching time.


1



The clock face shows the hour hand between 4 and 5, and the minute hand pointing to 7. This represents the time 4:35.

4:35      7:20      4:36


2



The clock face shows the hour hand between 8 and 9, and the minute hand pointing to 11. This represents the time 8:56.

8:56      11:40      8:55


3



The clock face shows the hour hand between 8 and 9, and the minute hand pointing to 4. This represents the time 8:20.

8:20      8:19      4:40

4



The clock face shows the hour hand between 8 and 9, and the minute hand pointing to 5. This represents the time 8:29.

8:29      6:40      8:30