Mitad y mitad

Nombre: _____ Fecha: _____

Colorea la mitad de cada figura.

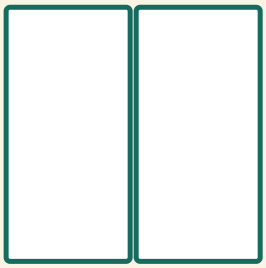

1

$\frac{1}{2}$ →

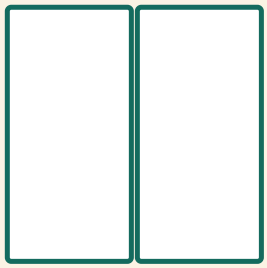

2

$\frac{1}{2}$ →

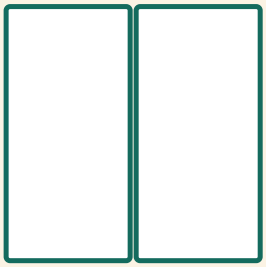

3

$\frac{1}{2}$ →

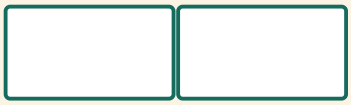

4

$\frac{1}{2}$ →