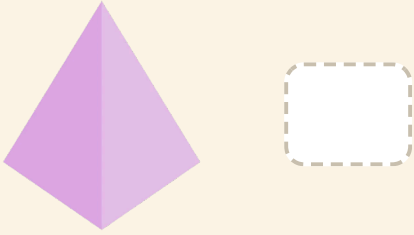


Cuenta las caras

Nombre: _____ Fecha: _____

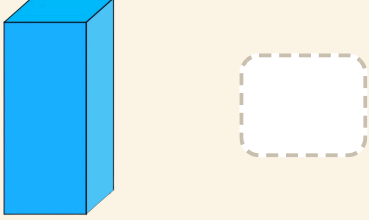
★ Escribe cuántas caras planas tiene cada cuerpo.

1



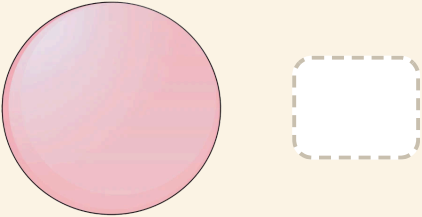
A purple pyramid is shown next to a dashed square box for writing the number of flat faces.

2




A blue rectangular prism is shown next to a dashed square box for writing the number of flat faces.

3



A red sphere is shown next to a dashed square box for writing the number of flat faces.

4



A purple cube is shown next to a dashed square box for writing the number of flat faces.