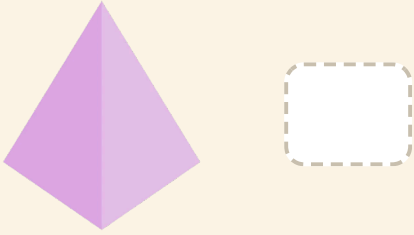


# Cuenta las aristas

Nombre: \_\_\_\_\_ Fecha: \_\_\_\_\_

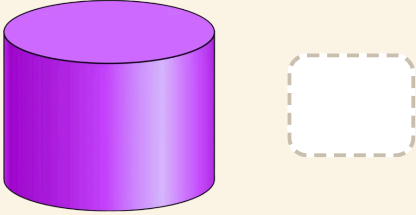
★ Escribe cuántas aristas tiene cada cuerpo.

1



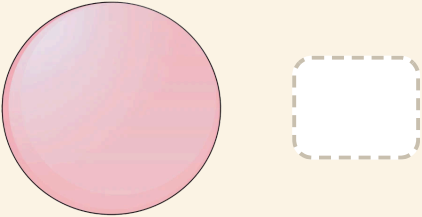
A purple pyramid is shown on the left. To its right is a dashed rectangular box for writing the number of edges.

2



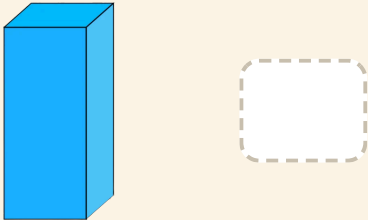
A purple cylinder is shown on the left. To its right is a dashed rectangular box for writing the number of edges.

3



A red sphere is shown on the left. To its right is a dashed rectangular box for writing the number of edges.

4



A blue rectangular prism is shown on the left. To its right is a dashed rectangular box for writing the number of edges.