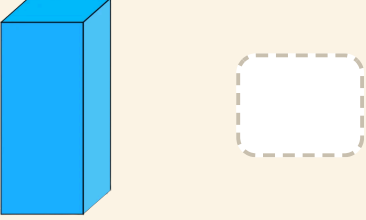


Cuenta las caras

Nombre: _____ Fecha: _____

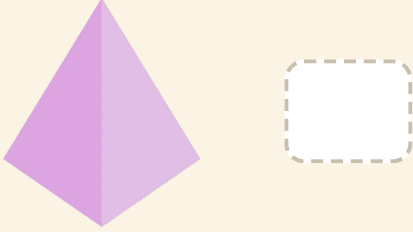
★ Escribe cuántas caras planas tiene cada cuerpo.

1




A blue rectangular prism is shown on the left. To its right is a dashed square box intended for the student to write the number of flat faces.

2



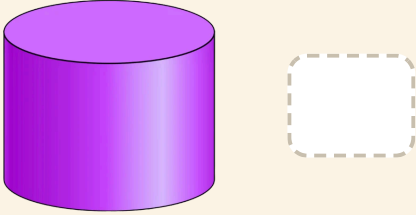
A purple square pyramid is shown on the left. To its right is a dashed square box intended for the student to write the number of flat faces.

3



A blue cube is shown on the left. To its right is a dashed square box intended for the student to write the number of flat faces.

4



A purple cylinder is shown on the left. To its right is a dashed square box intended for the student to write the number of flat faces.