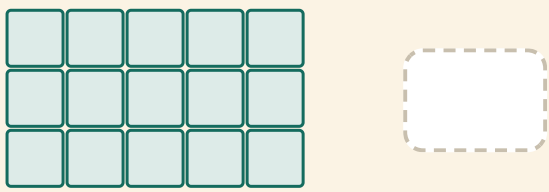


Recorre el borde

Nombre: _____ Fecha: _____


★ Cuenta las unidades del borde de cada rectángulo. Escribe el perímetro.

1




A 3x5 grid of 15 light blue squares is shown on the left. To its right is a dashed rounded rectangle representing the perimeter of the grid.

2



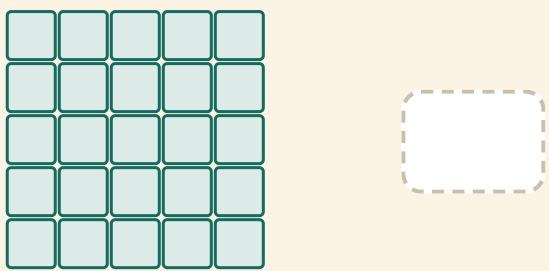
A 4x3 grid of 12 light blue squares is shown on the left. To its right is a dashed rounded rectangle representing the perimeter of the grid.

3



A 3x3 grid of 9 light blue squares is shown on the left. To its right is a dashed rounded rectangle representing the perimeter of the grid.

4



A 5x5 grid of 25 light blue squares is shown on the left. To its right is a dashed rounded rectangle representing the perimeter of the grid.