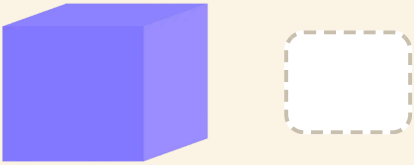


Cuenta las aristas

Nombre: _____ Fecha: _____

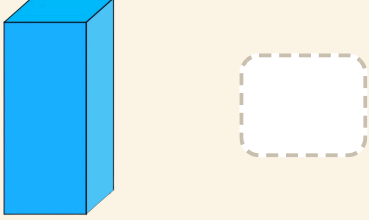
★ Escribe cuántas aristas tiene cada cuerpo.

1



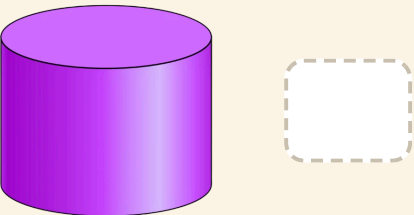
A purple cube is shown next to a dashed square box for writing the number of edges.

2



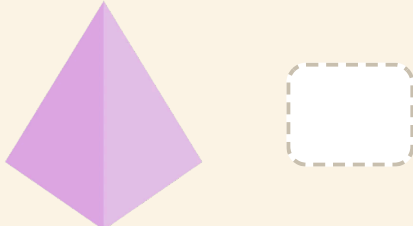
A blue rectangular prism is shown next to a dashed square box for writing the number of edges.

3



A purple cylinder is shown next to a dashed square box for writing the number of edges.

4



A purple pyramid is shown next to a dashed square box for writing the number of edges.