# Grupos difíciles

Nombre: _____ Fecha: _____

Cuenta los grupos iguales. Completa la multiplicación.

**1**

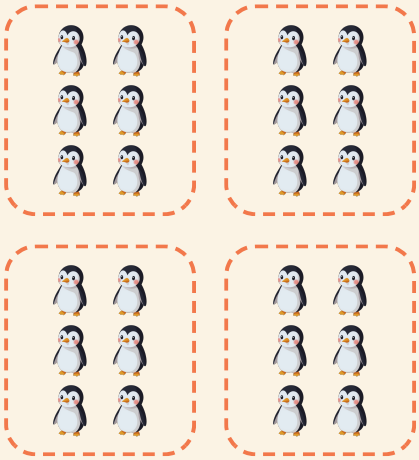

$4 \times 6 =$ ☐

**2**

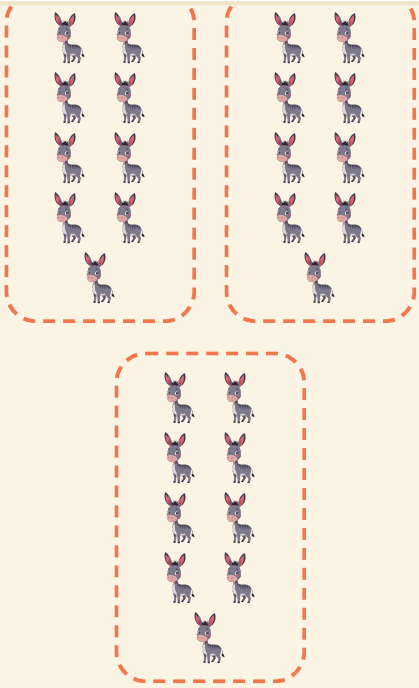

$3 \times 9 =$ ☐

**3**

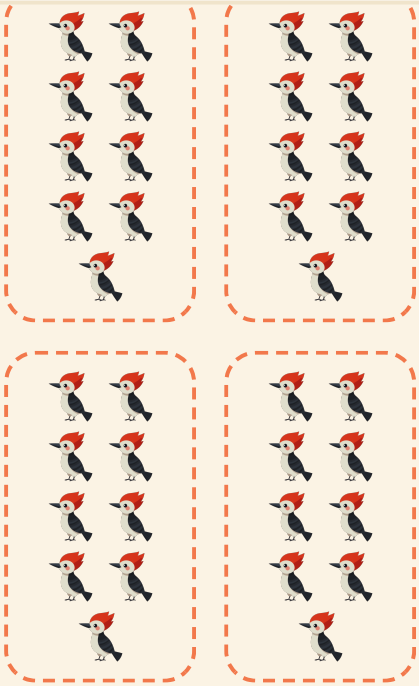

$4 \times 9 =$ ☐

**4**

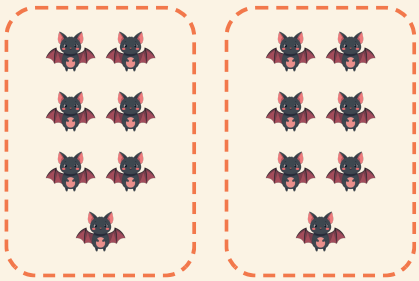

$2 \times 7 =$ ☐