Súmalo otra vez

Nombre: _____ Fecha: _____

Cada anillo tiene la misma cantidad. Completa la suma.

1

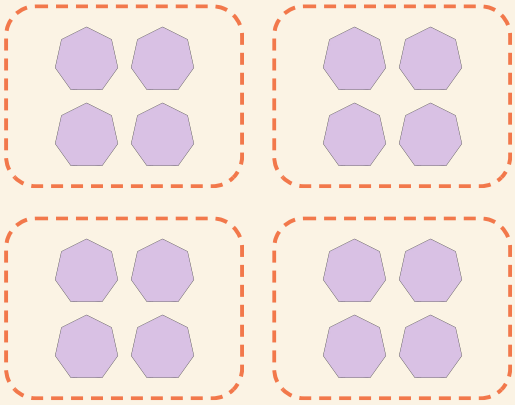

4 + 4 + 4 + 4 = ☐

2

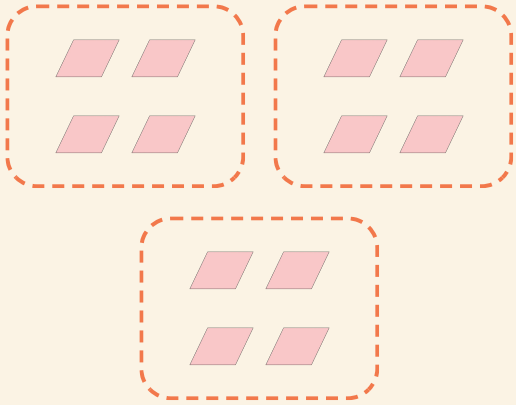

4 + 4 + 4 = ☐

3

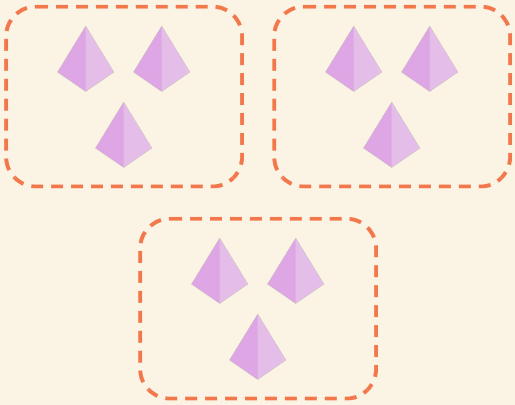

3 + 3 + 3 = ☐

4

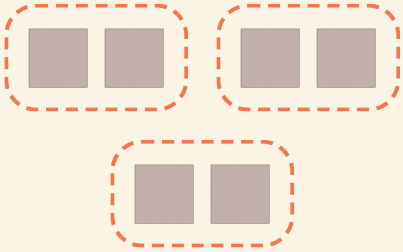

2 + 2 + 2 = ☐