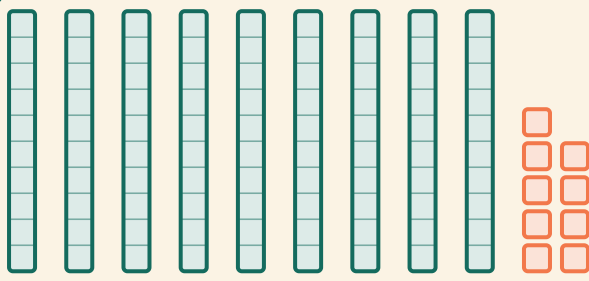


Decenas y unidades


Nombre: _____ Fecha: _____

 Cuenta las decenas y las unidades. Escribe el número.

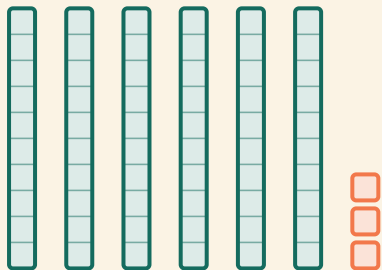
1




A set of 9 light blue tens rods, each with 10 small squares. To the right of the rods are 11 small orange squares arranged in two columns: a column of 5 squares and a column of 6 squares.




2




A set of 6 light blue tens rods, each with 10 small squares. To the right of the rods are 3 small orange squares arranged in a single column.



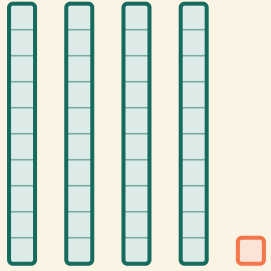
3



A set of 5 light blue tens rods, each with 10 small squares. To the right of the rods is 1 small orange square.



4



A set of 4 light blue tens rods, each with 10 small squares. To the right of the rods is 1 small orange square.

