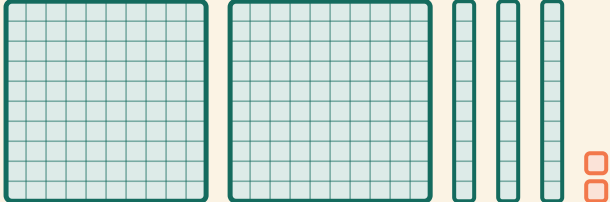


# Lee los bloques


Nombre: \_\_\_\_\_ Fecha: \_\_\_\_\_

★ Cuenta las centenas, decenas y unidades. Escribe el número que muestran.


1




Two large 10x10 grids (hundreds), two vertical rods (tens), and three vertical rods (ones) with two small squares (units) stacked on top of the last rod.




2




One large 10x10 grid (hundred), five vertical rods (tens), and eight small squares (units) arranged in two columns of four.




3



Three large 10x10 grids (hundreds), four vertical rods (tens), and eight small squares (units) arranged in two columns of four.



4



One large 10x10 grid (hundred), five vertical rods (tens), and eight small squares (units) arranged in two columns of four.

