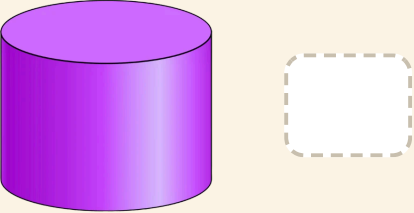


Laske tahkot

Nimi: _____ Päivämäärä: _____

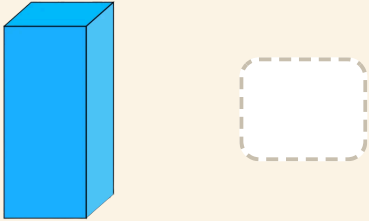
★ Kirjoita, montako tasaista tahkoa kullakin kappaleella on.

1




A purple cylinder is shown next to a dashed square. The cylinder has two circular faces and a curved side. The square is dashed, indicating it is a face of the cylinder.

2



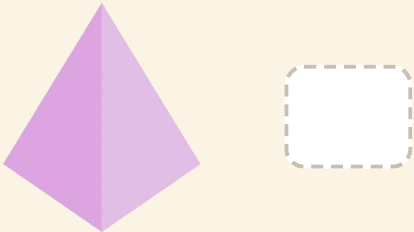
A blue rectangular prism is shown next to a dashed square. The prism has six rectangular faces. The square is dashed, indicating it is one of the faces of the prism.

3



A blue cube is shown next to a dashed square. The cube has six square faces. The square is dashed, indicating it is one of the faces of the cube.

4



A purple pyramid is shown next to a dashed square. The pyramid has a square base and four triangular faces. The square is dashed, indicating it is the base of the pyramid.