Montako akselia?

Nimi: _____ Päivämäärä: _____

Kirjoita, montako symmetria-akselia kullakin muodolla on.

1

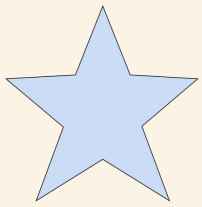

2

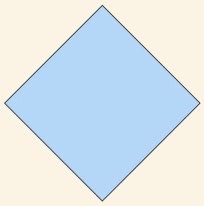

3

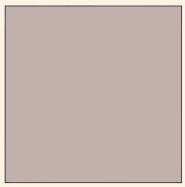

4

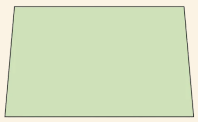

5

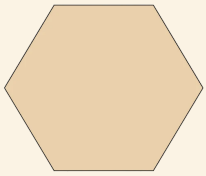

6

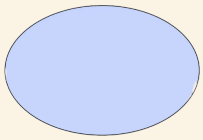