Vaikeat ryhmät

Nimi: _____ Päivämäärä: _____

Laske yhtä suuret ryhmät. Täydennä kertolasku.

1

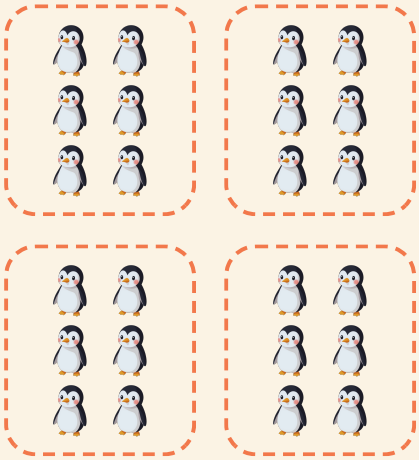

4 × 6 = ☐

2

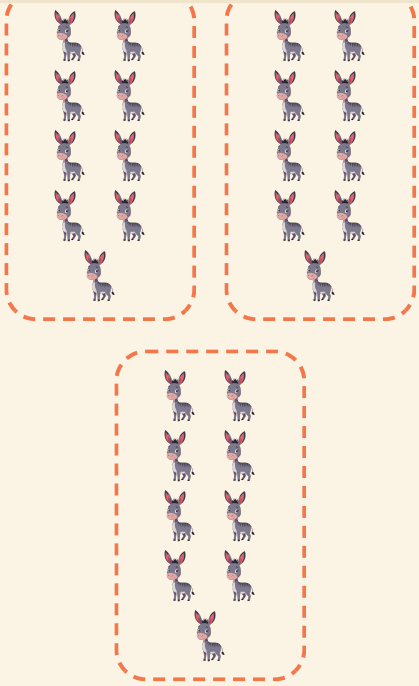

3 × 9 = ☐

3

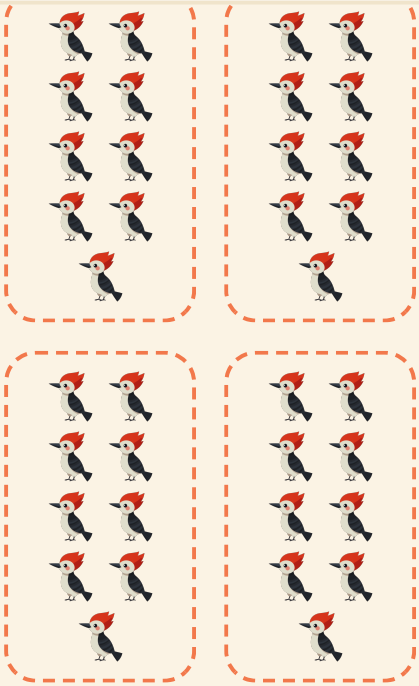

4 × 9 = ☐

4

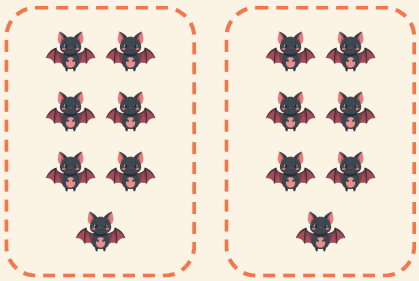

2 × 7 = ☐