Tiers et quarts

Prénom: _____ Date: _____

Colorie la fraction de chaque forme.

1

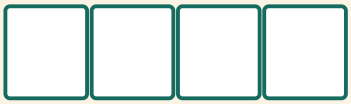

$\frac{3}{4}$ →

2

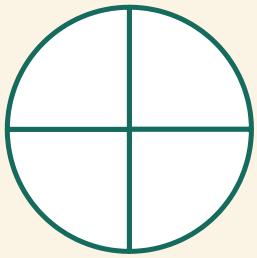

$\frac{2}{4}$ →

3

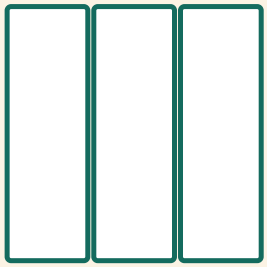

$\frac{1}{3}$ →

4

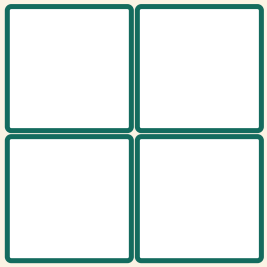

$\frac{1}{4}$ →