Nomme la fraction

Prénom: _____ Date: _____

Écris la fraction que montrent les parts coloriées.

1

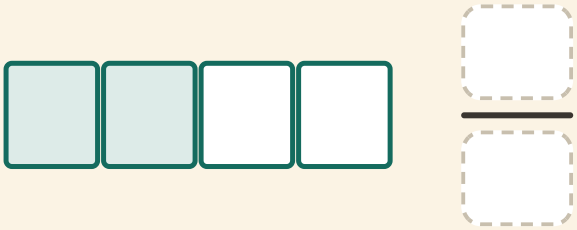

2

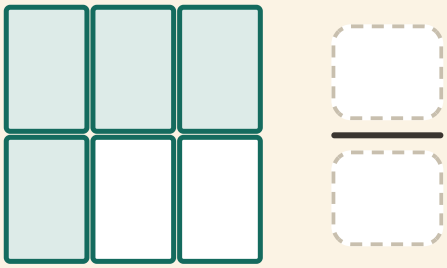

3

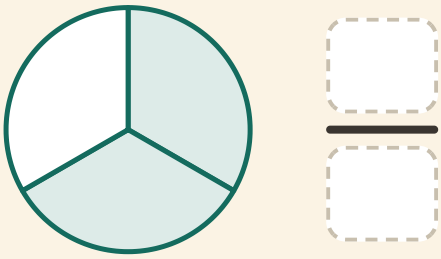

4

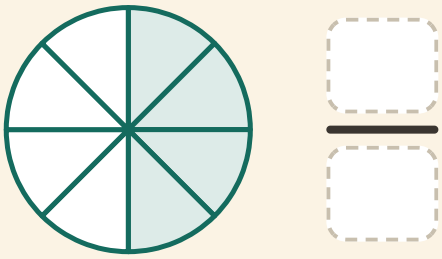