Compter les faces

Prénom: _____ Date: _____

Écris combien de faces plates a chaque solide.

1

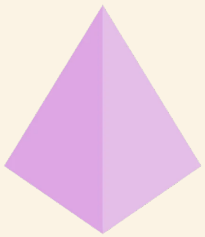

2

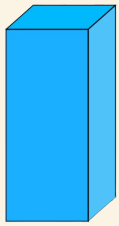

3

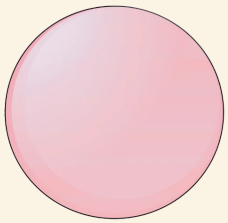

4

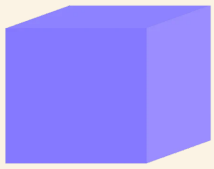