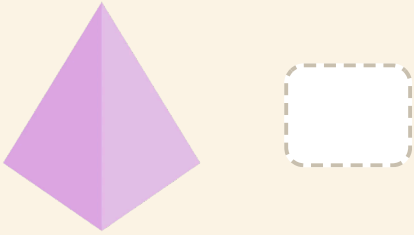


Compter les arêtes

Prénom: _____ Date: _____

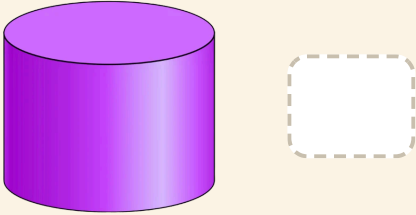
★ Écris combien d'arêtes a chaque solide.

1



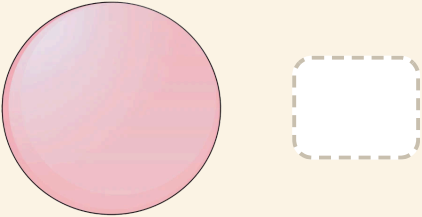
A purple pyramid is shown on the left. To its right is a dashed rectangular box for writing the number of edges.

2



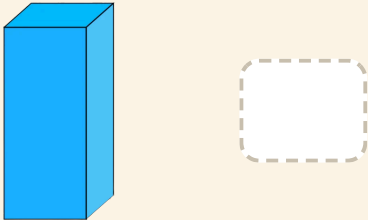
A purple cylinder is shown on the left. To its right is a dashed rectangular box for writing the number of edges.

3



A pink sphere is shown on the left. To its right is a dashed rectangular box for writing the number of edges.

4



A blue rectangular prism is shown on the left. To its right is a dashed rectangular box for writing the number of edges.